edexcel

# Adult Numeracy Skills for life

## Handling Data E2 (Adult Numeracy)

2006/2007 ALAN PRACTISE

advancing learning, changing lives

Adult Numeracy

Handling Data ( E2)

# PERSONAL DETAILS AND MARKS FOR CANDIDATE

edexcel

| Candidate's Name: | | | | | | | |
|---|---|---|---|---|---|---|---|
| Registration Number: | | | | | | | |

THE FOLLOWING SECTIONS TO BE COMPLETED BY THE ASSESSOR

| Centre Name: | | | | | | | |
|---|---|---|---|---|---|---|---|
| Centre Number: | | | | | | | |

| Assessor's Name: |
|---|
| Signature: |
| Date test taken: |

THE FOLLOWING DETAILS CONFIRM THAT THE ASSESSOR HAS IN NO WAY INFLUENCED THE OUTCOME OF THE ASSESSMENT.

IF THIS CANDIDATE HAS HAD ANY ASSISTANCE DURING THIS TEST PLEASE STATE THE NATURE OF THE ASSISTANCE AND WHO PROVIDED IT:

IF THERE ARE ANY SPECIAL CIRCUMSTANCES THAT MAY HAVE HAD A NEGATIVE EFFECT ON THE CANDIDATE'S PERFORMANCE IN THIS TEST PLEASE GIVE DETAILS.

| Internal Verifier's Name: |
|---|
| Signature: |
| Date verified: |

| QUESTION NO | MARKS AVAILABLE | MARKS GIVEN | EXTERNAL VERIFIER USE |
|---|---|---|---|
| 1 | 3 | | |
| 2 | 4 | | |
| 3 | 4 | | |
| 4 | 4 | | |
| 5 | 5 | | |
| 6 | 5 | | |
| | | | |
| | | | |
| TOTAL | 25 | | |
| % | 100% | | |
| Delete pass or fail as appropriate | | PASS - FAIL | PASS - FAIL |

(3 marks - 1 for each correct answer)

**Look at the menu below:**

## JOE'S CAFÉ - MONDAY MENU

### STARTERS

VEGETABLE SOUP
TOMATO SOUP
CHICKEN SOUP

### MAIN COURSES

TUNA SANDWICH
BACON SANDWICH
SAUSAGE SANDWICH
CHICKEN SALAD
BEANS ON TOAST
EGG ON TOAST

### SWEETS

APPLE PIE AND CUSTARD
ICE CREAM

### DRINKS

COFFEE
TEA
WATER

**Complete this tally chart to show how many choices there are for each course. The Starters tally has been done for you.**

| COURSE | TALLY |
|---|---|
| Starters | \|\|\| |
| Main Courses | |
| Sweets | |
| Drinks | |

(4 marks - 3 for a and 1 for b)

**2a.**

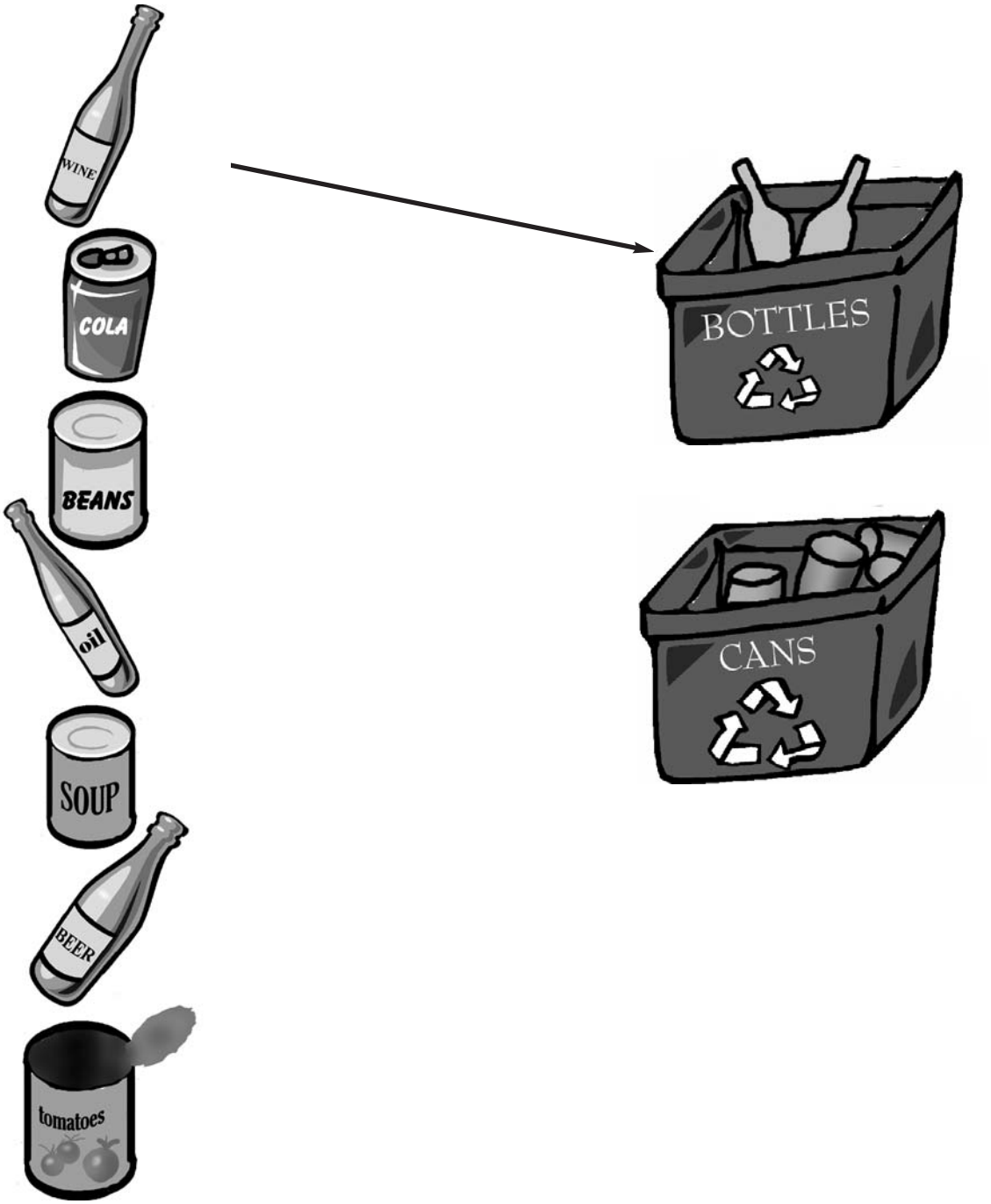

Sort the following items by type - draw a line to put them in the correct recycling box. ***One has been done for you.***

**2b.** Which recycling box has the most items? ***Tick ( ☑ ) one box.***

**Bottle Box** ☐ **Can Box** ☐

(4 marks - 1 each for a, b, c and d)

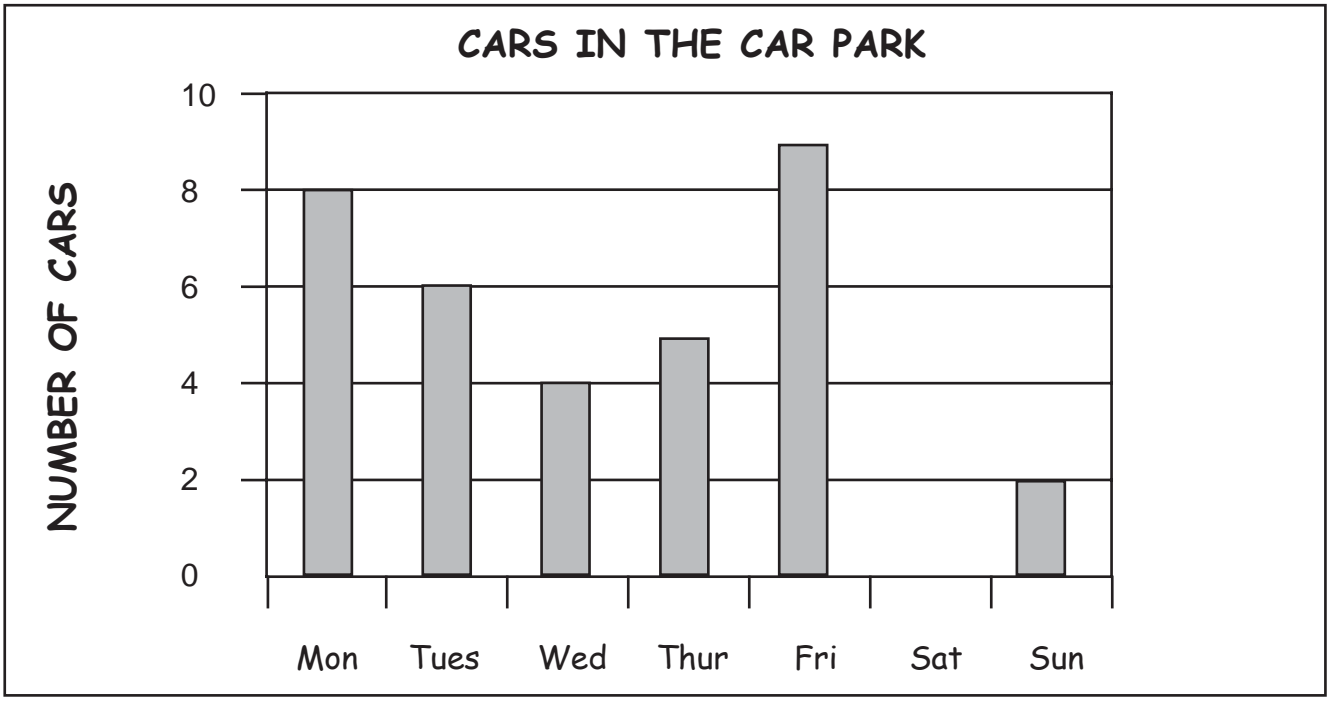


**3a.** How many cars were in the car park on Monday?
***Write your answer in the box.***

| |
|---|
| **cars** |

**3b.** What is the difference between the number of cars in the car park on Wednesday and Friday? ***Write your answer in the box.***

| |
|---|
| **cars** |

**3c.** There were 4 cars in the car park on Saturday.
***Draw the bar on the chart.***

**3d.** How many cars were in the car park altogether on Tuesday and Sunday? ***Tick ( ☑ ) one box.***

**6 cars** ☐ **7 cars** ☐ **8 cars** ☐

(4 marks - 1 each for a, b, c and d)

The table below lists some of Thelma's clothes

| ITEMS | RED | BLUE | GREEN |
|---|---|---|---|
| T-Shirts | 4 | 5 | 8 |
| Jumpers | 2 | 6 | 1 |
| Shorts | 7 | 9 | 2 |

**4a.** How many red jumpers does Thelma have?
***Write your answer in the box.***

**Answer:**

**4b.** Which colour of shorts does Thelma have the most of?
***Write your answer in the box.***

**Answer:**

**4c.** How many more green T-Shirts are there than red T-Shirts?
***Write your answer in the box.***

**Answer:**

**4d.** Which item of clothing does Thelma have most of? ***Tick ( ☑ ) one box.***

**T-Shirts** ☐ **Jumpers** ☐ **Shorts** ☐

(5 marks - 1 each for a, b, c, d and e)

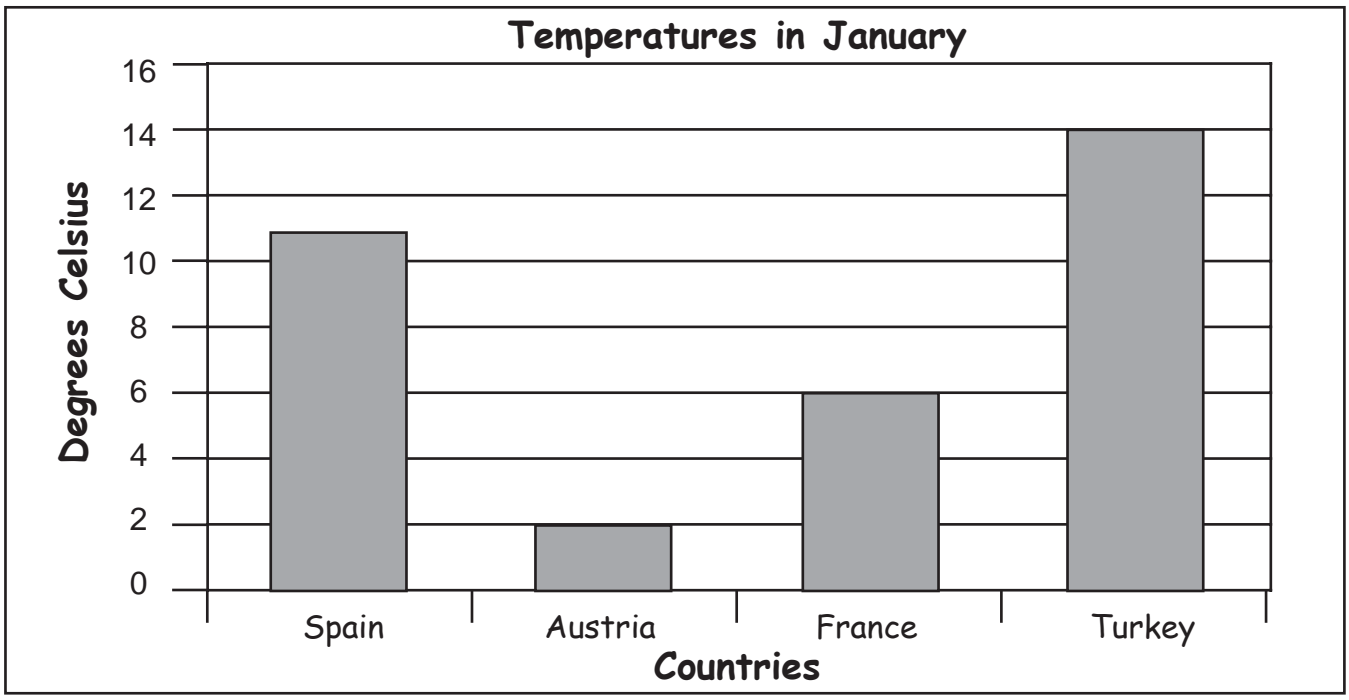


**5a.** Look at the bar chart. What is the temperature in France in January? ***Write your answer in the box below.***

| **Answer:** | ° **Celsius** |
|---|---|

**5b.** Which country has a temperature equal to 14° Celsius in January? ***Write your answer in the box below.***

| **Answer:** |
|---|

**5c.** Which country has the lowest temperature in January? ***Write your answer in the box below.***

| **Answer:** |
|---|

**5d.** Which country has a temperature of between 10° Celsius and 12° Celsius? ***Write your answer in the box below.***

| **Answer:** |
|---|

**5e.** The temperature in France is greater than the temperature in Austria. Is this true or false? ***Tick ( ☑ ) one box.***

**TRUE** ☐ **FALSE** ☐

(5 marks - 1 each for a, b and c and 2 for d)

The table shows the number of free minutes per week, for 4 mobile phones.

| Phones | Free minutes every week |
|---|---|
| Nora's | 85 |
| Sanjay's | 75 |
| Sam's | 80 |
| Dileep's | 45 |

**6a.** Nora's phone gives her 90 free minutes every week.
Is this true or false? ***Tick ( ☑ ) one box.***

**TRUE** ☐ **FALSE** ☐

**6b.** Sanjay's phone gives the most free minutes every week.
Is this true or false? ***Tick ( ☑ ) one box.***

**TRUE** ☐ **FALSE** ☐

**6c.** Dileep's phone gives the least free minutes every week.
Is this true or false? ***Tick ( ☑ ) one box.***

**TRUE** ☐ **FALSE** ☐

**6d.** Whose phones give more than 75 free minutes every week?
***Write your answers in the box below***

**Answer:**

THIS IS THE END OF THE TEST.